Name: _____ Date: _____

Activity Sheet 16

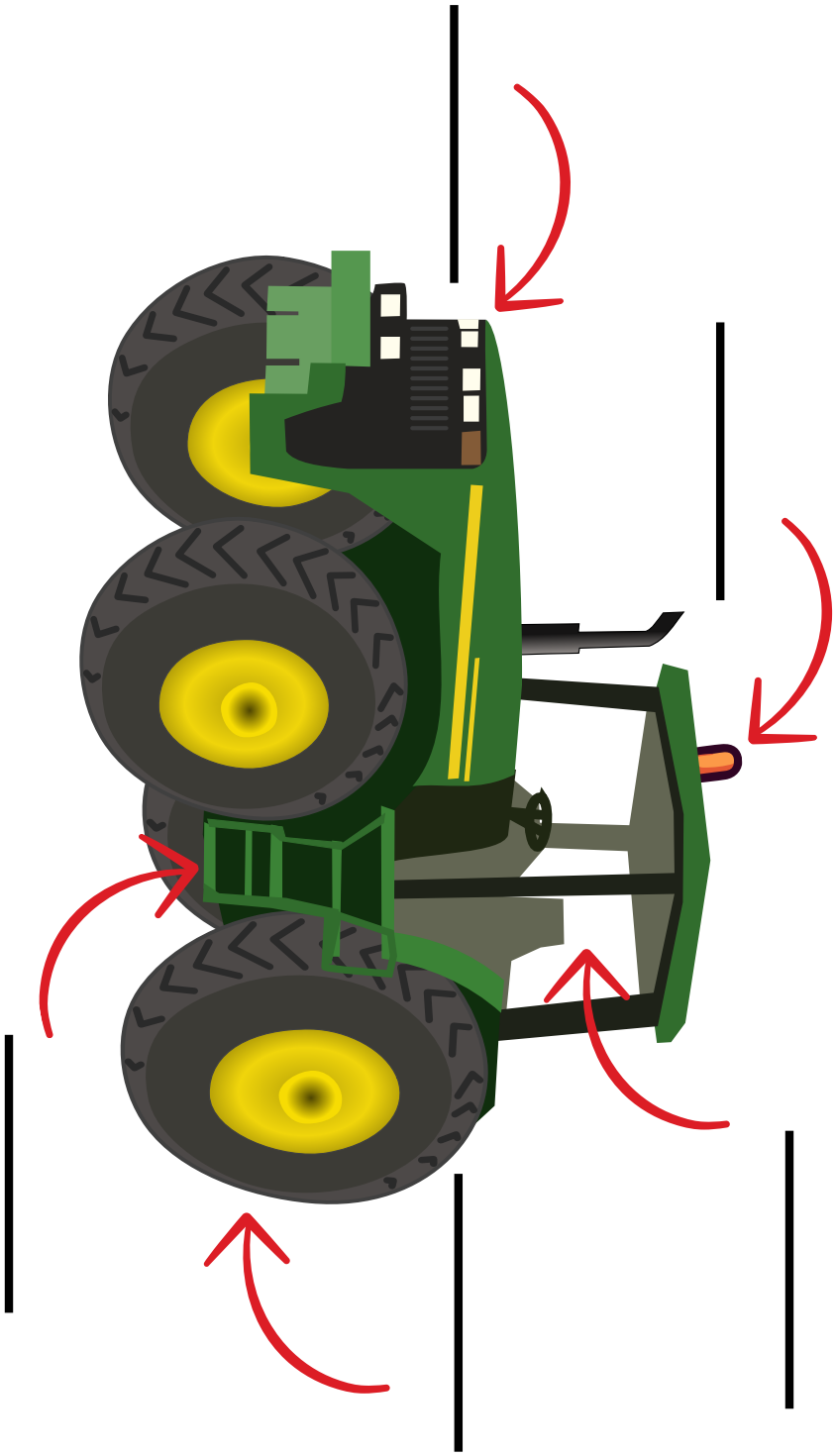

Can you name the parts of the tractor the arrows are pointing to?

Name: _____ Date: _____

Activity Sheet 17

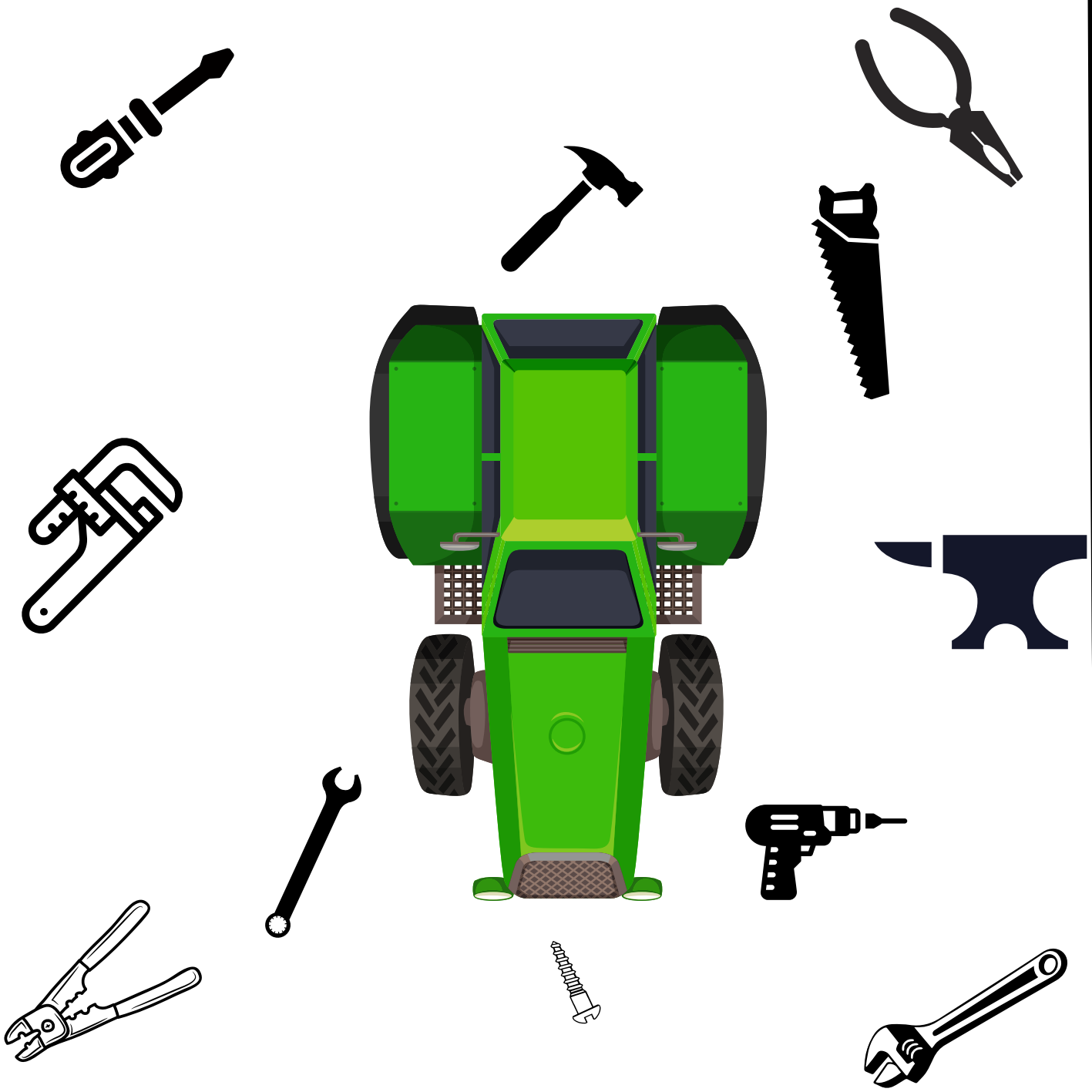

The tractor was in the shed getting repaired. Now there are lots of tools scattered around it. Can you circle the tools that you think would be in the blind spot of the driver if they were to drive away now?

Name: _____ Date: _____

Activity Sheet 18

The farmer requires differnt kinds of personal protection when carrying out different jobs on the farm. Draw the protection they will need for the following tasks:

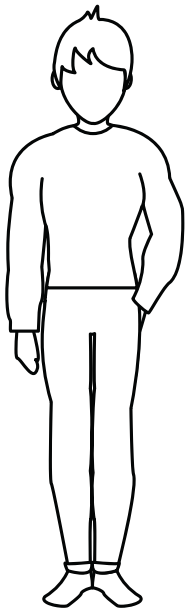

Cutting down a tree

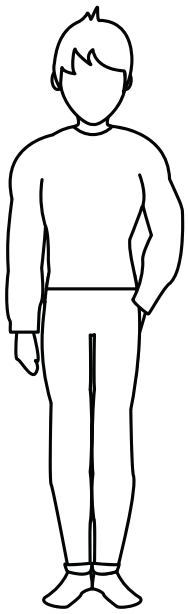

Using chemicals

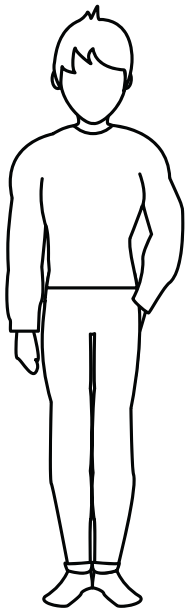

Using loud machinery or equipment

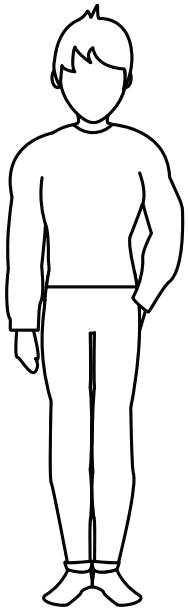

Moving heavy items on the farm

Name: _____ Date: _____

Activity Sheet 19

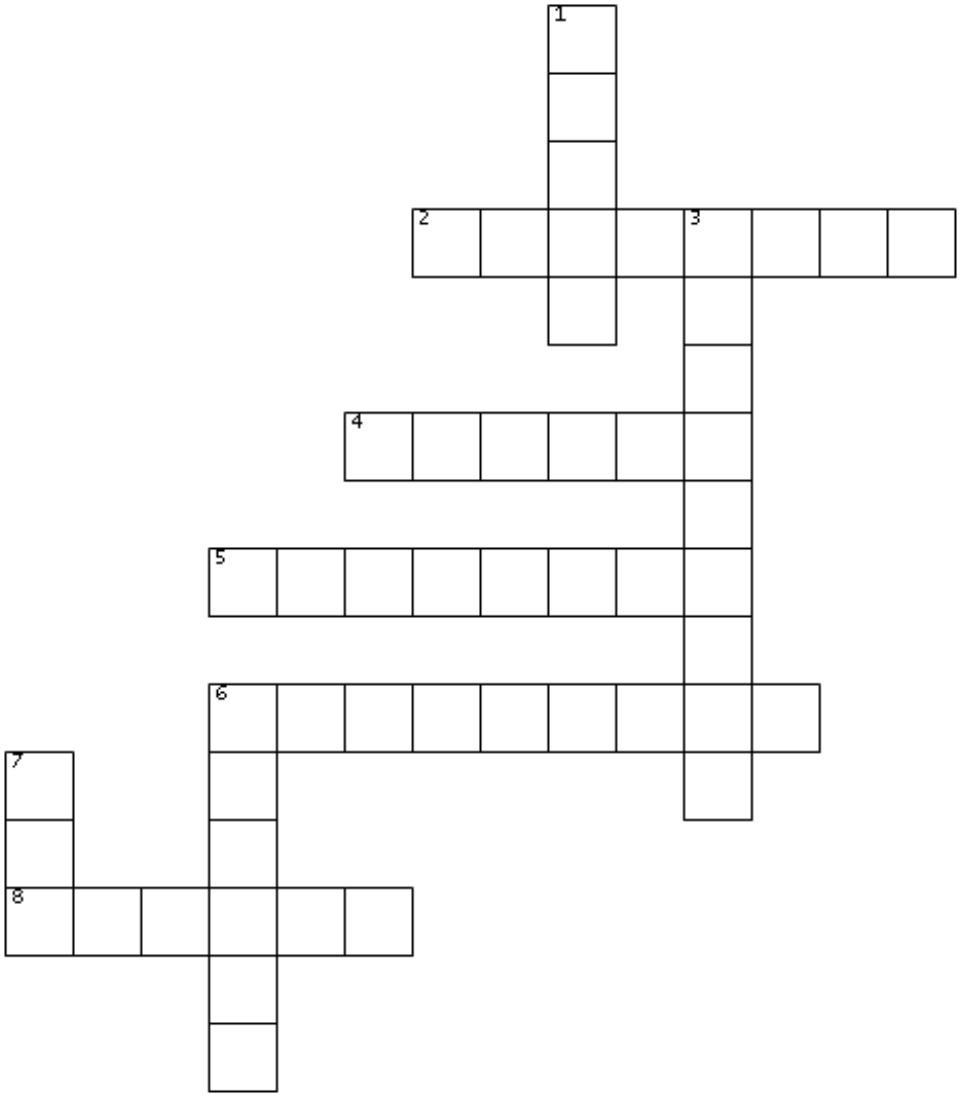

ACROSS

2. An outfit a farmer should wear on the farm
4. Protection for your head when riding a bicycle or quad bike
5. You should wear this as a passenger in a car or tractor
6. The driver of a tractor may not see you if you are in their _____
8. A flashing amber light on top of a tractor

DOWN

1. _____-Take-Off
3. The process of mixing slurry is known as _____
6. A flashing amber light on top of a tractor
7. A farmer sits in this part of the tractor

Name: _____ Date: _____

Activity Sheet 20

Design your own quad bike safety poster: